Counting Money - Level 1

Same coins and simple mixed coins

Count the coins. Write the total amount in cents.

Name: _____ Date: _____

1

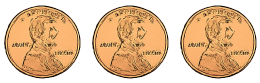

Total: _____ ¢

2

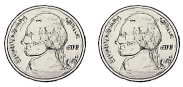

Total: _____ ¢

3

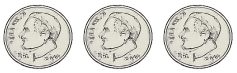

Total: _____ ¢

4

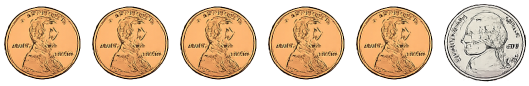

Total: _____ ¢

5

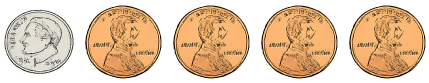

Total: _____ ¢

6

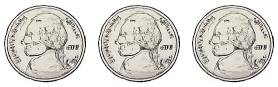

Total: _____ ¢

7

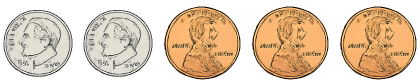

Total: _____ ¢

8

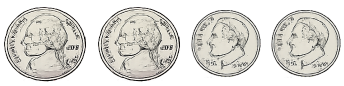

Total: _____ ¢

Counting Money - Level 1 Answer Key

Same coins and simple mixed coins

Use this page to check the answers.

Name: _____ Date: _____

1

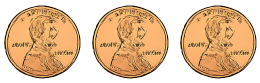

Total: 3¢

2

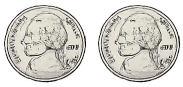

Total: 10¢

3

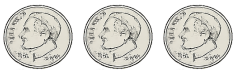

Total: 30¢

4

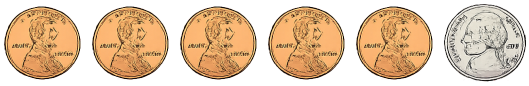

Total: 10¢

5

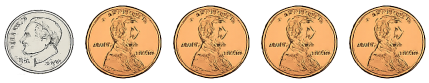

Total: 14¢

6

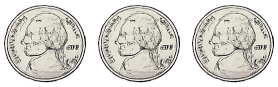

Total: 15¢

7

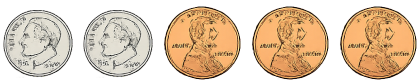

Total: 23¢

8

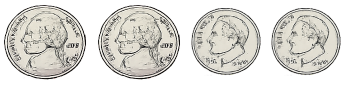

Total: 30¢