Counting Money - Level 2

Mixed coins including quarters

Count the mixed coins. Write the total amount in cents.

Name: _____ Date: _____

1

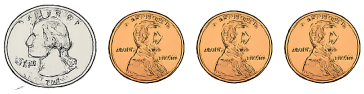

Total: _____ ¢

2

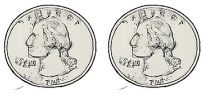

Total: _____ ¢

3

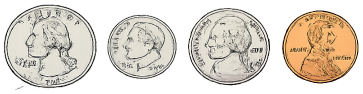

Total: _____ ¢

4

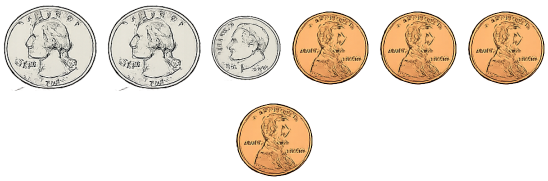

Total: _____ ¢

5

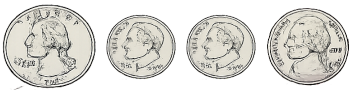

Total: _____ ¢

6

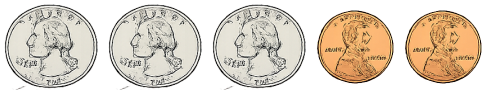

Total: _____ ¢

7

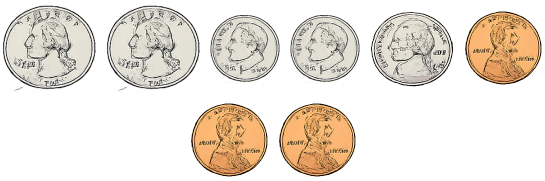

Total: _____ ¢

8

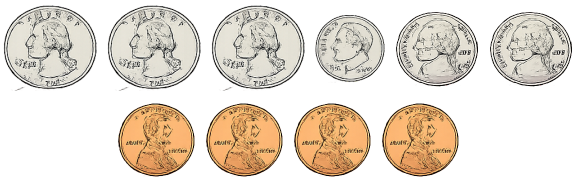

Total: _____ ¢