Counting Money - Level 2

Mixed coins including quarters

Count the mixed coins. Write the total amount in cents.

Name: _____ Date: _____

1

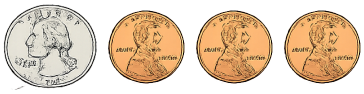

Total: _____ ¢

2

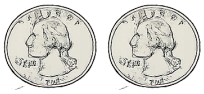

Total: _____ ¢

3

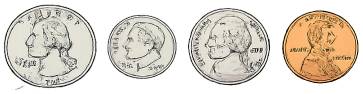

Total: _____ ¢

4

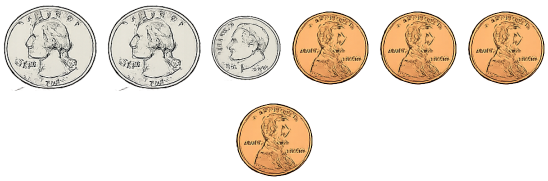

Total: _____ ¢

5

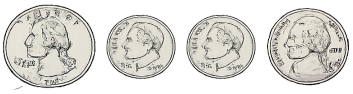

Total: _____ ¢

6

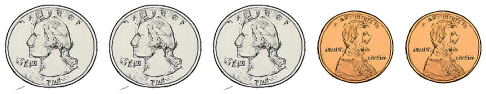

Total: _____ ¢

7

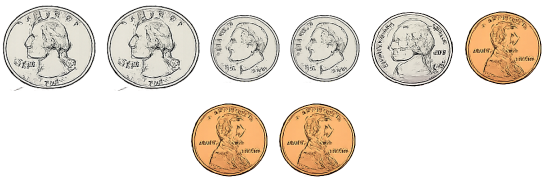

Total: _____ ¢

8

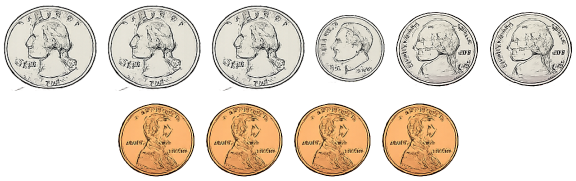

Total: _____ ¢

Counting Money - Level 2 Answer Key

Mixed coins including quarters

Use this page to check the answers.

Name: _____ Date: _____

1

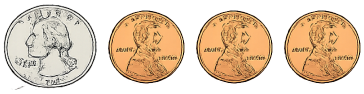

Total: 28¢

2

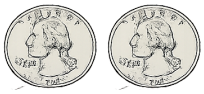

Total: 50¢

3

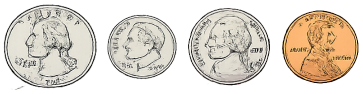

Total: 41¢

4

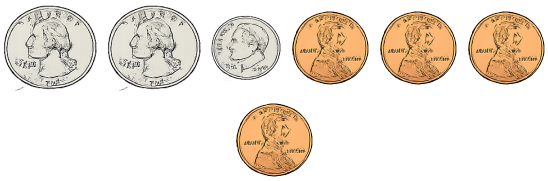

Total: 64¢

5

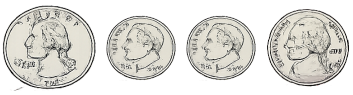

Total: 50¢

6

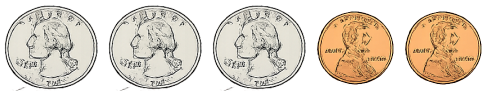

Total: 77¢

7

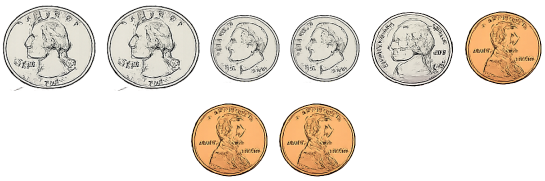

Total: 78¢

8

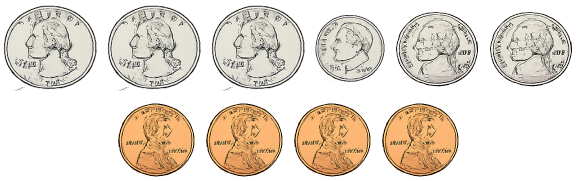

Total: 99¢