Counting Money - Level 3

Bills and coins

Count the bills and coins. Write the total using dollars and cents.

Name: _____ Date: _____

1

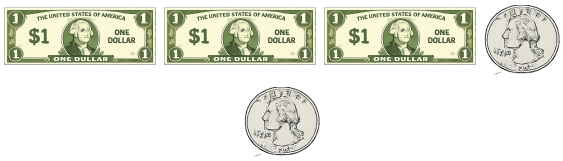

Total: $ _____

2

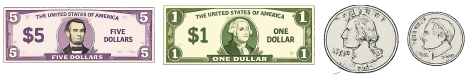

Total: $ _____

3

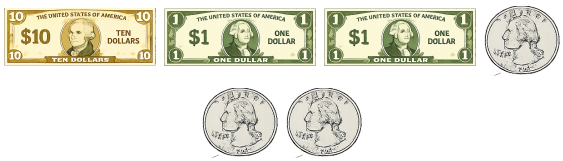

Total: $ _____

4

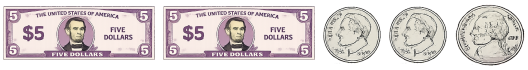

Total: $ _____

5

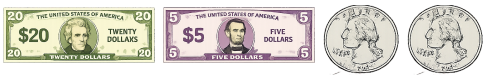

Total: $ _____

6

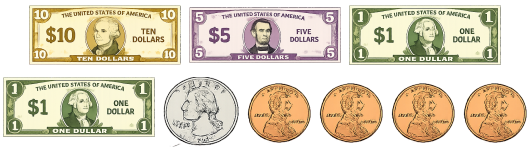

Total: $ _____

7

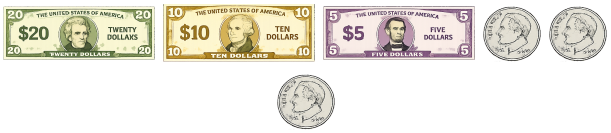

Total: $ _____

8

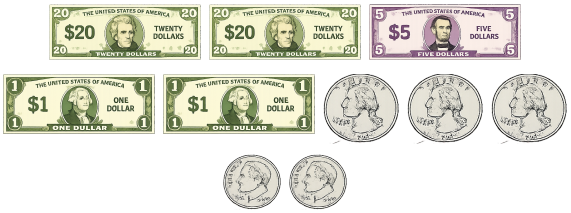

Total: $ _____