Counting Money - Level 3

Bills and coins

Count the bills and coins. Write the total using dollars and cents.

Name: _____ Date: _____

1

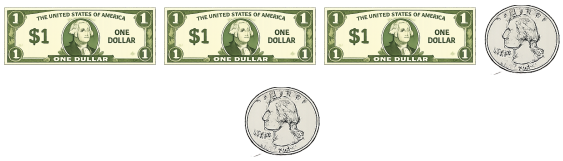

Total: $ _____

2

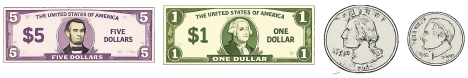

Total: $ _____

3

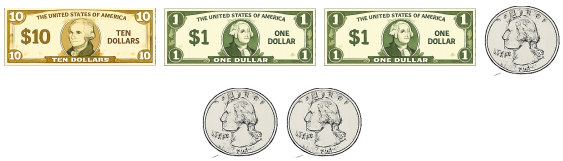

Total: $ _____

4

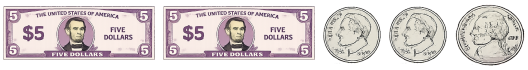

Total: $ _____

5

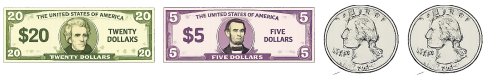

Total: $ _____

6

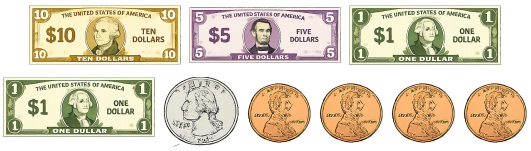

Total: $ _____

7

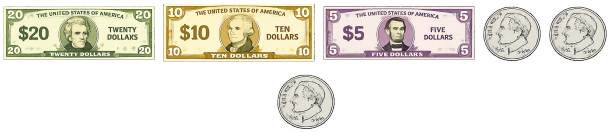

Total: $ _____

8

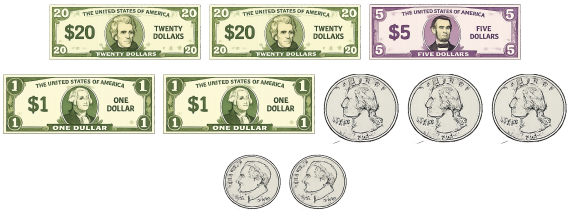

Total: $ _____

Counting Money - Level 3 Answer Key

Bills and coins

Use this page to check the answers.

Name: _____ Date: _____

1

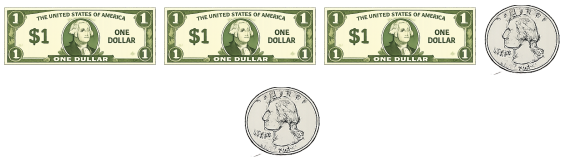

Total: $3.50

2

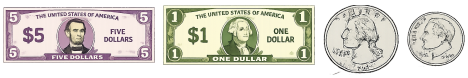

Total: $6.35

3

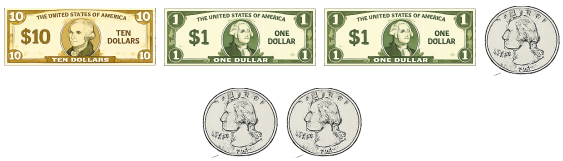

Total: $12.75

4

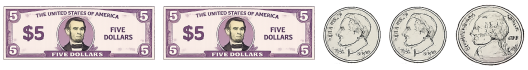

Total: $10.25

5

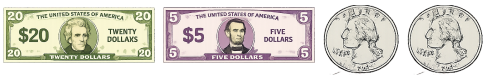

Total: $25.50

6

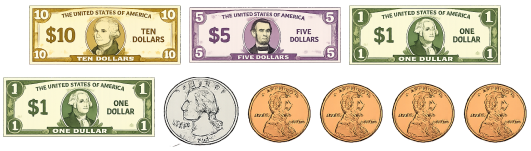

Total: $17.29

7

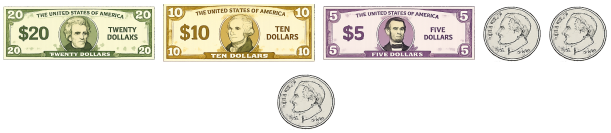

Total: $35.30

8

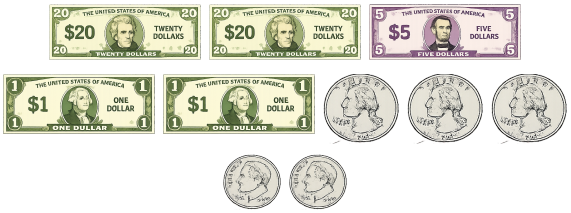

Total: $47.95